Completing Weight Chart (American)

Name:

Fill in the chart and then answer the questions.

	Pounds (lb)	Ounces (oz)
	1	16
1)	2	
2)	3	
3)	4	
4)	5	
5)	6	
6)	7	
7)	8	
8)	9	
9)	10	
10)	11	

11) If an object weighed 2 pounds, how many ounces would it weigh?

12) If an object weighed 112 ounces, how many pounds would it weigh?

13) If an object weighed 10 pounds, how many ounces would it weigh?

14) If an object weighed 48 ounces, how many pounds would it weigh?

15) If an object weighed 8 pounds, how many ounces would it weigh?

16) If an object weighed 144 ounces, how many pounds would it weigh?

17) If an object weighed 4 pounds, how many ounces would it weigh?

18) If an object weighed 11 pounds, how many ounces would it weigh?

19) If an object weighed 96 ounces, how many pounds would it weigh?

20) If an object weighed 5 pounds, how many ounces would it weigh?

Answers

1. _____
2. _____
3. _____
4. _____
5. _____
6. _____
7. _____
8. _____
9. _____
10. _____
11. _____
12. _____
13. _____
14. _____
15. _____
16. _____
17. _____
18. _____
19. _____
20. _____

1-10	95	90	85	80	75	70	65	60	55	50
11-20	45	40	35	30	25	20	15	10	5	0

Completing Weight Chart (American) Name: **Answer Key**

Fill in the chart and then answer the questions.

	Pounds (lb)	Ounces (oz)
	1	16
1)	2	32
2)	3	48
3)	4	64
4)	5	80
5)	6	96
6)	7	112
7)	8	128
8)	9	144
9)	10	160
10)	11	176

11) If an object weighed 2 pounds, how many ounces would it weigh?

12) If an object weighed 112 ounces, how many pounds would it weigh?

13) If an object weighed 10 pounds, how many ounces would it weigh?

14) If an object weighed 48 ounces, how many pounds would it weigh?

15) If an object weighed 8 pounds, how many ounces would it weigh?

16) If an object weighed 144 ounces, how many pounds would it weigh?

17) If an object weighed 4 pounds, how many ounces would it weigh?

18) If an object weighed 11 pounds, how many ounces would it weigh?

19) If an object weighed 96 ounces, how many pounds would it weigh?

20) If an object weighed 5 pounds, how many ounces would it weigh?

Answers

1. 32
2. 48
3. 64
4. 80
5. 96
6. 112
7. 128
8. 144
9. 160
10. 176
11. 32
12. 7
13. 160
14. 3
15. 128
16. 9
17. 64
18. 176
19. 6
20. 80

1-10	95	90	85	80	75	70	65	60	55	50
11-20	45	40	35	30	25	20	15	10	5	0

Completing Weight Chart (American) Name:

Fill in the chart and then answer the questions.

	Pounds (lb)	Ounces (oz)
	1	16
1)	2	
2)	3	
3)	4	
4)	5	
5)	6	
6)	7	
7)	8	
8)	9	
9)	10	
10)	11	

11) If an object weighed 10 pounds, how many ounces would it weigh?

12) If an object weighed 8 pounds, how many ounces would it weigh?

13) If an object weighed 6 pounds, how many ounces would it weigh?

14) If an object weighed 9 pounds, how many ounces would it weigh?

15) If an object weighed 32 ounces, how many pounds would it weigh?

16) If an object weighed 11 pounds, how many ounces would it weigh?

17) If an object weighed 4 pounds, how many ounces would it weigh?

18) If an object weighed 3 pounds, how many ounces would it weigh?

19) If an object weighed 112 ounces, how many pounds would it weigh?

20) If an object weighed 80 ounces, how many pounds would it weigh?

Answers

1. _____
2. _____
3. _____
4. _____
5. _____
6. _____
7. _____
8. _____
9. _____
10. _____
11. _____
12. _____
13. _____
14. _____
15. _____
16. _____
17. _____
18. _____
19. _____
20. _____

1-10	95	90	85	80	75	70	65	60	55	50
11-20	45	40	35	30	25	20	15	10	5	0

Completing Weight Chart (American) Name: **Answer Key**

Fill in the chart and then answer the questions.

	Pounds (lb)	Ounces (oz)
	1	16
1)	2	32
2)	3	48
3)	4	64
4)	5	80
5)	6	96
6)	7	112
7)	8	128
8)	9	144
9)	10	160
10)	11	176

11) If an object weighed 10 pounds, how many ounces would it weigh?

12) If an object weighed 8 pounds, how many ounces would it weigh?

13) If an object weighed 6 pounds, how many ounces would it weigh?

14) If an object weighed 9 pounds, how many ounces would it weigh?

15) If an object weighed 32 ounces, how many pounds would it weigh?

16) If an object weighed 11 pounds, how many ounces would it weigh?

17) If an object weighed 4 pounds, how many ounces would it weigh?

18) If an object weighed 3 pounds, how many ounces would it weigh?

19) If an object weighed 112 ounces, how many pounds would it weigh?

20) If an object weighed 80 ounces, how many pounds would it weigh?

Answers

1. 32
2. 48
3. 64
4. 80
5. 96
6. 112
7. 128
8. 144
9. 160
10. 176
11. 160
12. 128
13. 96
14. 144
15. 2
16. 176
17. 64
18. 48
19. 7
20. 5

1-10	95	90	85	80	75	70	65	60	55	50
11-20	45	40	35	30	25	20	15	10	5	0

Completing Weight Chart (American) Name:

Fill in the chart and then answer the questions.

	Pounds (lb)	Ounces (oz)
	1	16
1)	2	
2)	3	
3)	4	
4)	5	
5)	6	
6)	7	
7)	8	
8)	9	
9)	10	
10)	11	

11) If an object weighed 6 pounds, how many ounces would it weigh?

12) If an object weighed 176 ounces, how many pounds would it weigh?

13) If an object weighed 8 pounds, how many ounces would it weigh?

14) If an object weighed 4 pounds, how many ounces would it weigh?

15) If an object weighed 144 ounces, how many pounds would it weigh?

16) If an object weighed 32 ounces, how many pounds would it weigh?

17) If an object weighed 3 pounds, how many ounces would it weigh?

18) If an object weighed 160 ounces, how many pounds would it weigh?

19) If an object weighed 112 ounces, how many pounds would it weigh?

20) If an object weighed 5 pounds, how many ounces would it weigh?

Answers

1. _____
2. _____
3. _____
4. _____
5. _____
6. _____
7. _____
8. _____
9. _____
10. _____
11. _____
12. _____
13. _____
14. _____
15. _____
16. _____
17. _____
18. _____
19. _____
20. _____

1-10	95	90	85	80	75	70	65	60	55	50
11-20	45	40	35	30	25	20	15	10	5	0

Completing Weight Chart (American) Name: **Answer Key**

Fill in the chart and then answer the questions.

	Pounds (lb)	Ounces (oz)
	1	16
1)	2	32
2)	3	48
3)	4	64
4)	5	80
5)	6	96
6)	7	112
7)	8	128
8)	9	144
9)	10	160
10)	11	176

11) If an object weighed 6 pounds, how many ounces would it weigh?

12) If an object weighed 176 ounces, how many pounds would it weigh?

13) If an object weighed 8 pounds, how many ounces would it weigh?

14) If an object weighed 4 pounds, how many ounces would it weigh?

15) If an object weighed 144 ounces, how many pounds would it weigh?

16) If an object weighed 32 ounces, how many pounds would it weigh?

17) If an object weighed 3 pounds, how many ounces would it weigh?

18) If an object weighed 160 ounces, how many pounds would it weigh?

19) If an object weighed 112 ounces, how many pounds would it weigh?

20) If an object weighed 5 pounds, how many ounces would it weigh?

Answers

1. 32
2. 48
3. 64
4. 80
5. 96
6. 112
7. 128
8. 144
9. 160
10. 176
11. 96
12. 11
13. 128
14. 64
15. 9
16. 2
17. 48
18. 10
19. 7
20. 80

1-10	95	90	85	80	75	70	65	60	55	50
11-20	45	40	35	30	25	20	15	10	5	0

Completing Weight Chart (American) Name:

Fill in the chart and then answer the questions.

	Pounds (lb)	Ounces (oz)
	1	16
1)	2	
2)	3	
3)	4	
4)	5	
5)	6	
6)	7	
7)	8	
8)	9	
9)	10	
10)	11	

11) If an object weighed 48 ounces, how many pounds would it weigh?

12) If an object weighed 80 ounces, how many pounds would it weigh?

13) If an object weighed 144 ounces, how many pounds would it weigh?

14) If an object weighed 160 ounces, how many pounds would it weigh?

15) If an object weighed 112 ounces, how many pounds would it weigh?

16) If an object weighed 128 ounces, how many pounds would it weigh?

17) If an object weighed 6 pounds, how many ounces would it weigh?

18) If an object weighed 64 ounces, how many pounds would it weigh?

19) If an object weighed 2 pounds, how many ounces would it weigh?

20) If an object weighed 11 pounds, how many ounces would it weigh?

Answers

1. _____
2. _____
3. _____
4. _____
5. _____
6. _____
7. _____
8. _____
9. _____
10. _____
11. _____
12. _____
13. _____
14. _____
15. _____
16. _____
17. _____
18. _____
19. _____
20. _____

1-10	95	90	85	80	75	70	65	60	55	50
11-20	45	40	35	30	25	20	15	10	5	0

Completing Weight Chart (American) Name: **Answer Key**

Fill in the chart and then answer the questions.

	Pounds (lb)	Ounces (oz)
	1	16
1)	2	32
2)	3	48
3)	4	64
4)	5	80
5)	6	96
6)	7	112
7)	8	128
8)	9	144
9)	10	160
10)	11	176

11) If an object weighed 48 ounces, how many pounds would it weigh?

12) If an object weighed 80 ounces, how many pounds would it weigh?

13) If an object weighed 144 ounces, how many pounds would it weigh?

14) If an object weighed 160 ounces, how many pounds would it weigh?

15) If an object weighed 112 ounces, how many pounds would it weigh?

16) If an object weighed 128 ounces, how many pounds would it weigh?

17) If an object weighed 6 pounds, how many ounces would it weigh?

18) If an object weighed 64 ounces, how many pounds would it weigh?

19) If an object weighed 2 pounds, how many ounces would it weigh?

20) If an object weighed 11 pounds, how many ounces would it weigh?

Answers

1. 32
2. 48
3. 64
4. 80
5. 96
6. 112
7. 128
8. 144
9. 160
10. 176
11. 3
12. 5
13. 9
14. 10
15. 7
16. 8
17. 96
18. 4
19. 32
20. 176

1-10	95	90	85	80	75	70	65	60	55	50
11-20	45	40	35	30	25	20	15	10	5	0

Completing Weight Chart (American)

Name:

Fill in the chart and then answer the questions.

	Pounds (lb)	Ounces (oz)
	1	16
1)	2	
2)	3	
3)	4	
4)	5	
5)	6	
6)	7	
7)	8	
8)	9	
9)	10	
10)	11	

11) If an object weighed 9 pounds, how many ounces would it weigh?

12) If an object weighed 5 pounds, how many ounces would it weigh?

13) If an object weighed 32 ounces, how many pounds would it weigh?

14) If an object weighed 176 ounces, how many pounds would it weigh?

15) If an object weighed 112 ounces, how many pounds would it weigh?

16) If an object weighed 160 ounces, how many pounds would it weigh?

17) If an object weighed 48 ounces, how many pounds would it weigh?

18) If an object weighed 6 pounds, how many ounces would it weigh?

19) If an object weighed 64 ounces, how many pounds would it weigh?

20) If an object weighed 8 pounds, how many ounces would it weigh?

Answers

1. _____
2. _____
3. _____
4. _____
5. _____
6. _____
7. _____
8. _____
9. _____
10. _____
11. _____
12. _____
13. _____
14. _____
15. _____
16. _____
17. _____
18. _____
19. _____
20. _____

1-10	95	90	85	80	75	70	65	60	55	50
11-20	45	40	35	30	25	20	15	10	5	0

Completing Weight Chart (American) Name: **Answer Key**

Fill in the chart and then answer the questions.

	Pounds (lb)	Ounces (oz)
	1	16
1)	2	32
2)	3	48
3)	4	64
4)	5	80
5)	6	96
6)	7	112
7)	8	128
8)	9	144
9)	10	160
10)	11	176

11) If an object weighed 9 pounds, how many ounces would it weigh?

12) If an object weighed 5 pounds, how many ounces would it weigh?

13) If an object weighed 32 ounces, how many pounds would it weigh?

14) If an object weighed 176 ounces, how many pounds would it weigh?

15) If an object weighed 112 ounces, how many pounds would it weigh?

16) If an object weighed 160 ounces, how many pounds would it weigh?

17) If an object weighed 48 ounces, how many pounds would it weigh?

18) If an object weighed 6 pounds, how many ounces would it weigh?

19) If an object weighed 64 ounces, how many pounds would it weigh?

20) If an object weighed 8 pounds, how many ounces would it weigh?

Answers

1. 32
2. 48
3. 64
4. 80
5. 96
6. 112
7. 128
8. 144
9. 160
10. 176
11. 144
12. 80
13. 2
14. 11
15. 7
16. 10
17. 3
18. 96
19. 4
20. 128

1-10	95	90	85	80	75	70	65	60	55	50
11-20	45	40	35	30	25	20	15	10	5	0

Completing Weight Chart (American) Name:

Fill in the chart and then answer the questions.

	Pounds (lb)	Ounces (oz)
	1	16
1)	2	
2)	3	
3)	4	
4)	5	
5)	6	
6)	7	
7)	8	
8)	9	
9)	10	
10)	11	

11) If an object weighed 11 pounds, how many ounces would it weigh?

12) If an object weighed 3 pounds, how many ounces would it weigh?

13) If an object weighed 112 ounces, how many pounds would it weigh?

14) If an object weighed 4 pounds, how many ounces would it weigh?

15) If an object weighed 144 ounces, how many pounds would it weigh?

16) If an object weighed 5 pounds, how many ounces would it weigh?

17) If an object weighed 160 ounces, how many pounds would it weigh?

18) If an object weighed 2 pounds, how many ounces would it weigh?

19) If an object weighed 128 ounces, how many pounds would it weigh?

20) If an object weighed 6 pounds, how many ounces would it weigh?

Answers

1. _____
2. _____
3. _____
4. _____
5. _____
6. _____
7. _____
8. _____
9. _____
10. _____
11. _____
12. _____
13. _____
14. _____
15. _____
16. _____
17. _____
18. _____
19. _____
20. _____

1-10	95	90	85	80	75	70	65	60	55	50
11-20	45	40	35	30	25	20	15	10	5	0

Completing Weight Chart (American) Name: **Answer Key**

Fill in the chart and then answer the questions.

	Pounds (lb)	Ounces (oz)
	1	16
1)	2	32
2)	3	48
3)	4	64
4)	5	80
5)	6	96
6)	7	112
7)	8	128
8)	9	144
9)	10	160
10)	11	176

11) If an object weighed 11 pounds, how many ounces would it weigh?

12) If an object weighed 3 pounds, how many ounces would it weigh?

13) If an object weighed 112 ounces, how many pounds would it weigh?

14) If an object weighed 4 pounds, how many ounces would it weigh?

15) If an object weighed 144 ounces, how many pounds would it weigh?

16) If an object weighed 5 pounds, how many ounces would it weigh?

17) If an object weighed 160 ounces, how many pounds would it weigh?

18) If an object weighed 2 pounds, how many ounces would it weigh?

19) If an object weighed 128 ounces, how many pounds would it weigh?

20) If an object weighed 6 pounds, how many ounces would it weigh?

Answers

1. **32**
2. **48**
3. **64**
4. **80**
5. **96**
6. **112**
7. **128**
8. **144**
9. **160**
10. **176**
11. **176**
12. **48**
13. **7**
14. **64**
15. **9**
16. **80**
17. **10**
18. **32**
19. **8**
20. **96**

1-10	95	90	85	80	75	70	65	60	55	50
11-20	45	40	35	30	25	20	15	10	5	0

Completing Weight Chart (American)

Name:

Fill in the chart and then answer the questions.

	Pounds (lb)	Ounces (oz)
	1	16
1)	2	
2)	3	
3)	4	
4)	5	
5)	6	
6)	7	
7)	8	
8)	9	
9)	10	
10)	11	

11) If an object weighed 144 ounces, how many pounds would it weigh?

12) If an object weighed 80 ounces, how many pounds would it weigh?

13) If an object weighed 32 ounces, how many pounds would it weigh?

14) If an object weighed 11 pounds, how many ounces would it weigh?

15) If an object weighed 64 ounces, how many pounds would it weigh?

16) If an object weighed 8 pounds, how many ounces would it weigh?

17) If an object weighed 3 pounds, how many ounces would it weigh?

18) If an object weighed 160 ounces, how many pounds would it weigh?

19) If an object weighed 7 pounds, how many ounces would it weigh?

20) If an object weighed 6 pounds, how many ounces would it weigh?

Answers

1. _____
2. _____
3. _____
4. _____
5. _____
6. _____
7. _____
8. _____
9. _____
10. _____
11. _____
12. _____
13. _____
14. _____
15. _____
16. _____
17. _____
18. _____
19. _____
20. _____

1-10	95	90	85	80	75	70	65	60	55	50
11-20	45	40	35	30	25	20	15	10	5	0

Completing Weight Chart (American) Name: **Answer Key**

Fill in the chart and then answer the questions.

	Pounds (lb)	Ounces (oz)
	1	16
1)	2	32
2)	3	48
3)	4	64
4)	5	80
5)	6	96
6)	7	112
7)	8	128
8)	9	144
9)	10	160
10)	11	176

11) If an object weighed 144 ounces, how many pounds would it weigh?

12) If an object weighed 80 ounces, how many pounds would it weigh?

13) If an object weighed 32 ounces, how many pounds would it weigh?

14) If an object weighed 11 pounds, how many ounces would it weigh?

15) If an object weighed 64 ounces, how many pounds would it weigh?

16) If an object weighed 8 pounds, how many ounces would it weigh?

17) If an object weighed 3 pounds, how many ounces would it weigh?

18) If an object weighed 160 ounces, how many pounds would it weigh?

19) If an object weighed 7 pounds, how many ounces would it weigh?

20) If an object weighed 6 pounds, how many ounces would it weigh?

Answers

1. 32
2. 48
3. 64
4. 80
5. 96
6. 112
7. 128
8. 144
9. 160
10. 176
11. 9
12. 5
13. 2
14. 176
15. 4
16. 128
17. 48
18. 10
19. 112
20. 96

1-10	95	90	85	80	75	70	65	60	55	50
11-20	45	40	35	30	25	20	15	10	5	0

Completing Weight Chart (American) Name:

Fill in the chart and then answer the questions.

	Pounds (lb)	Ounces (oz)
	1	16
1)	2	
2)	3	
3)	4	
4)	5	
5)	6	
6)	7	
7)	8	
8)	9	
9)	10	
10)	11	

11) If an object weighed 9 pounds, how many ounces would it weigh?

12) If an object weighed 128 ounces, how many pounds would it weigh?

13) If an object weighed 2 pounds, how many ounces would it weigh?

14) If an object weighed 7 pounds, how many ounces would it weigh?

15) If an object weighed 176 ounces, how many pounds would it weigh?

16) If an object weighed 6 pounds, how many ounces would it weigh?

17) If an object weighed 160 ounces, how many pounds would it weigh?

18) If an object weighed 3 pounds, how many ounces would it weigh?

19) If an object weighed 5 pounds, how many ounces would it weigh?

20) If an object weighed 4 pounds, how many ounces would it weigh?

Answers

1. _____
2. _____
3. _____
4. _____
5. _____
6. _____
7. _____
8. _____
9. _____
10. _____
11. _____
12. _____
13. _____
14. _____
15. _____
16. _____
17. _____
18. _____
19. _____
20. _____

1-10	95	90	85	80	75	70	65	60	55	50
11-20	45	40	35	30	25	20	15	10	5	0

Completing Weight Chart (American) Name: **Answer Key**

Fill in the chart and then answer the questions.

	Pounds (lb)	Ounces (oz)
	1	16
1)	2	32
2)	3	48
3)	4	64
4)	5	80
5)	6	96
6)	7	112
7)	8	128
8)	9	144
9)	10	160
10)	11	176

11) If an object weighed 9 pounds, how many ounces would it weigh?

12) If an object weighed 128 ounces, how many pounds would it weigh?

13) If an object weighed 2 pounds, how many ounces would it weigh?

14) If an object weighed 7 pounds, how many ounces would it weigh?

15) If an object weighed 176 ounces, how many pounds would it weigh?

16) If an object weighed 6 pounds, how many ounces would it weigh?

17) If an object weighed 160 ounces, how many pounds would it weigh?

18) If an object weighed 3 pounds, how many ounces would it weigh?

19) If an object weighed 5 pounds, how many ounces would it weigh?

20) If an object weighed 4 pounds, how many ounces would it weigh?

Answers

1. **32**
2. **48**
3. **64**
4. **80**
5. **96**
6. **112**
7. **128**
8. **144**
9. **160**
10. **176**
11. **144**
12. **8**
13. **32**
14. **112**
15. **11**
16. **96**
17. **10**
18. **48**
19. **80**
20. **64**

1-10	95	90	85	80	75	70	65	60	55	50
11-20	45	40	35	30	25	20	15	10	5	0

Completing Weight Chart (American) Name:

Fill in the chart and then answer the questions.

	Pounds (lb)	Ounces (oz)
	1	16
1)	2	
2)	3	
3)	4	
4)	5	
5)	6	
6)	7	
7)	8	
8)	9	
9)	10	
10)	11	

11) If an object weighed 7 pounds, how many ounces would it weigh?

12) If an object weighed 176 ounces, how many pounds would it weigh?

13) If an object weighed 32 ounces, how many pounds would it weigh?

14) If an object weighed 96 ounces, how many pounds would it weigh?

15) If an object weighed 64 ounces, how many pounds would it weigh?

16) If an object weighed 8 pounds, how many ounces would it weigh?

17) If an object weighed 144 ounces, how many pounds would it weigh?

18) If an object weighed 3 pounds, how many ounces would it weigh?

19) If an object weighed 80 ounces, how many pounds would it weigh?

20) If an object weighed 10 pounds, how many ounces would it weigh?

Answers

1. _____
2. _____
3. _____
4. _____
5. _____
6. _____
7. _____
8. _____
9. _____
10. _____
11. _____
12. _____
13. _____
14. _____
15. _____
16. _____
17. _____
18. _____
19. _____
20. _____

1-10	95	90	85	80	75	70	65	60	55	50
11-20	45	40	35	30	25	20	15	10	5	0

Completing Weight Chart (American) Name: **Answer Key**

Fill in the chart and then answer the questions.

	Pounds (lb)	Ounces (oz)
	1	16
1)	2	32
2)	3	48
3)	4	64
4)	5	80
5)	6	96
6)	7	112
7)	8	128
8)	9	144
9)	10	160
10)	11	176

11) If an object weighed 7 pounds, how many ounces would it weigh?

12) If an object weighed 176 ounces, how many pounds would it weigh?

13) If an object weighed 32 ounces, how many pounds would it weigh?

14) If an object weighed 96 ounces, how many pounds would it weigh?

15) If an object weighed 64 ounces, how many pounds would it weigh?

16) If an object weighed 8 pounds, how many ounces would it weigh?

17) If an object weighed 144 ounces, how many pounds would it weigh?

18) If an object weighed 3 pounds, how many ounces would it weigh?

19) If an object weighed 80 ounces, how many pounds would it weigh?

20) If an object weighed 10 pounds, how many ounces would it weigh?

Answers

1. 32
2. 48
3. 64
4. 80
5. 96
6. 112
7. 128
8. 144
9. 160
10. 176
11. 112
12. 11
13. 2
14. 6
15. 4
16. 128
17. 9
18. 48
19. 5
20. 160

1-10	95	90	85	80	75	70	65	60	55	50
11-20	45	40	35	30	25	20	15	10	5	0

Completing Weight Chart (American) Name:

Fill in the chart and then answer the questions.

	Pounds (lb)	Ounces (oz)
	1	16
1)	2	
2)	3	
3)	4	
4)	5	
5)	6	
6)	7	
7)	8	
8)	9	
9)	10	
10)	11	

11) If an object weighed 144 ounces, how many pounds would it weigh?

12) If an object weighed 4 pounds, how many ounces would it weigh?

13) If an object weighed 3 pounds, how many ounces would it weigh?

14) If an object weighed 10 pounds, how many ounces would it weigh?

15) If an object weighed 6 pounds, how many ounces would it weigh?

16) If an object weighed 11 pounds, how many ounces would it weigh?

17) If an object weighed 8 pounds, how many ounces would it weigh?

18) If an object weighed 2 pounds, how many ounces would it weigh?

19) If an object weighed 112 ounces, how many pounds would it weigh?

20) If an object weighed 80 ounces, how many pounds would it weigh?

Answers

1. _____
2. _____
3. _____
4. _____
5. _____
6. _____
7. _____
8. _____
9. _____
10. _____
11. _____
12. _____
13. _____
14. _____
15. _____
16. _____
17. _____
18. _____
19. _____
20. _____

1-10	95	90	85	80	75	70	65	60	55	50
11-20	45	40	35	30	25	20	15	10	5	0

Completing Weight Chart (American) Name: **Answer Key**

Fill in the chart and then answer the questions.

	Pounds (lb)	Ounces (oz)
	1	16
1)	2	32
2)	3	48
3)	4	64
4)	5	80
5)	6	96
6)	7	112
7)	8	128
8)	9	144
9)	10	160
10)	11	176

11) If an object weighed 144 ounces, how many pounds would it weigh?

12) If an object weighed 4 pounds, how many ounces would it weigh?

13) If an object weighed 3 pounds, how many ounces would it weigh?

14) If an object weighed 10 pounds, how many ounces would it weigh?

15) If an object weighed 6 pounds, how many ounces would it weigh?

16) If an object weighed 11 pounds, how many ounces would it weigh?

17) If an object weighed 8 pounds, how many ounces would it weigh?

18) If an object weighed 2 pounds, how many ounces would it weigh?

19) If an object weighed 112 ounces, how many pounds would it weigh?

20) If an object weighed 80 ounces, how many pounds would it weigh?

Answers

1. 32
2. 48
3. 64
4. 80
5. 96
6. 112
7. 128
8. 144
9. 160
10. 176
11. 9
12. 64
13. 48
14. 160
15. 96
16. 176
17. 128
18. 32
19. 7
20. 5

1-10	95	90	85	80	75	70	65	60	55	50
11-20	45	40	35	30	25	20	15	10	5	0